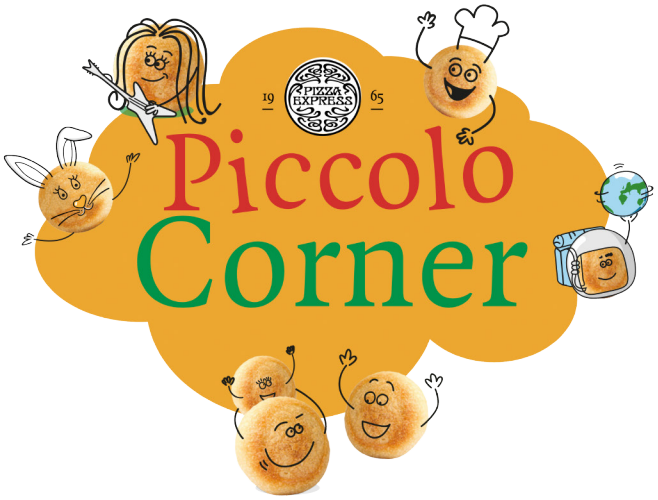

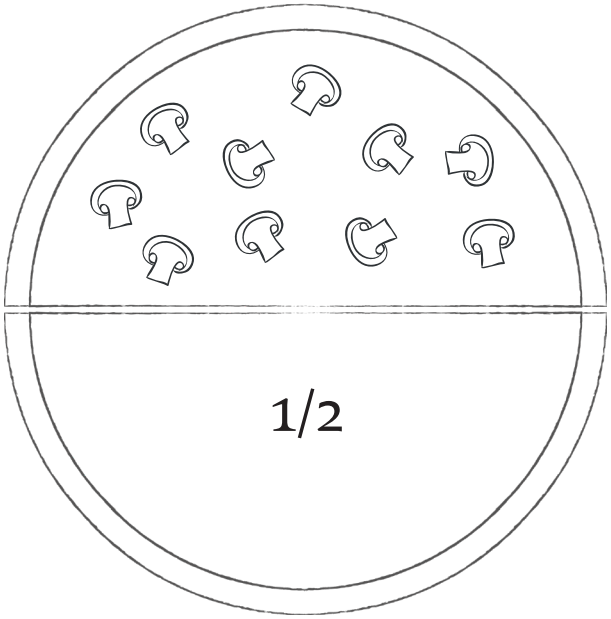

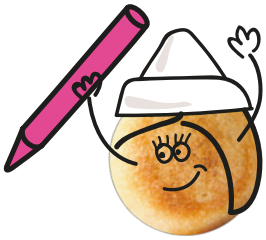

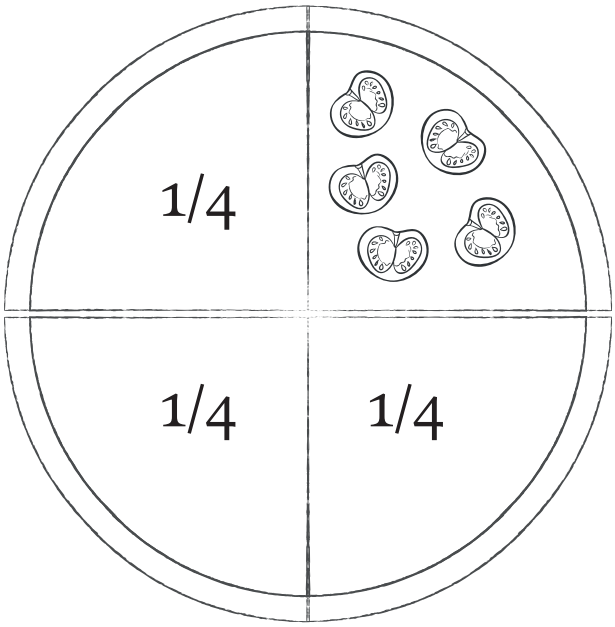

We've cut our pizza base into two equal pieces.
Each piece is called **a half** or **1/2**

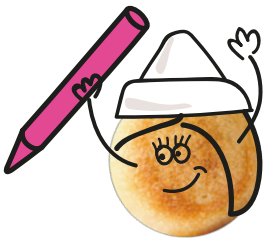

We've put mushrooms on 1/2 of our pizza.

We've cut our pizza base into 4 equal pieces.
Each piece is called a **quarter** or **1/4**

We've put tomato on 1/4 of our pizza.

Let's play a game with pizza.

1.

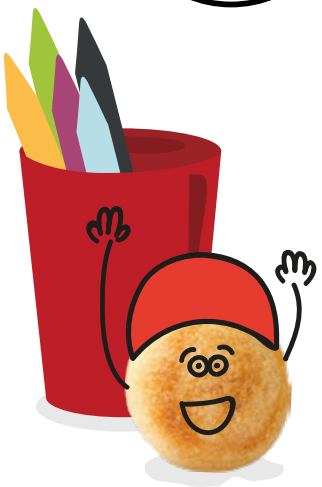

Split the pizza below into **halves**.
2.

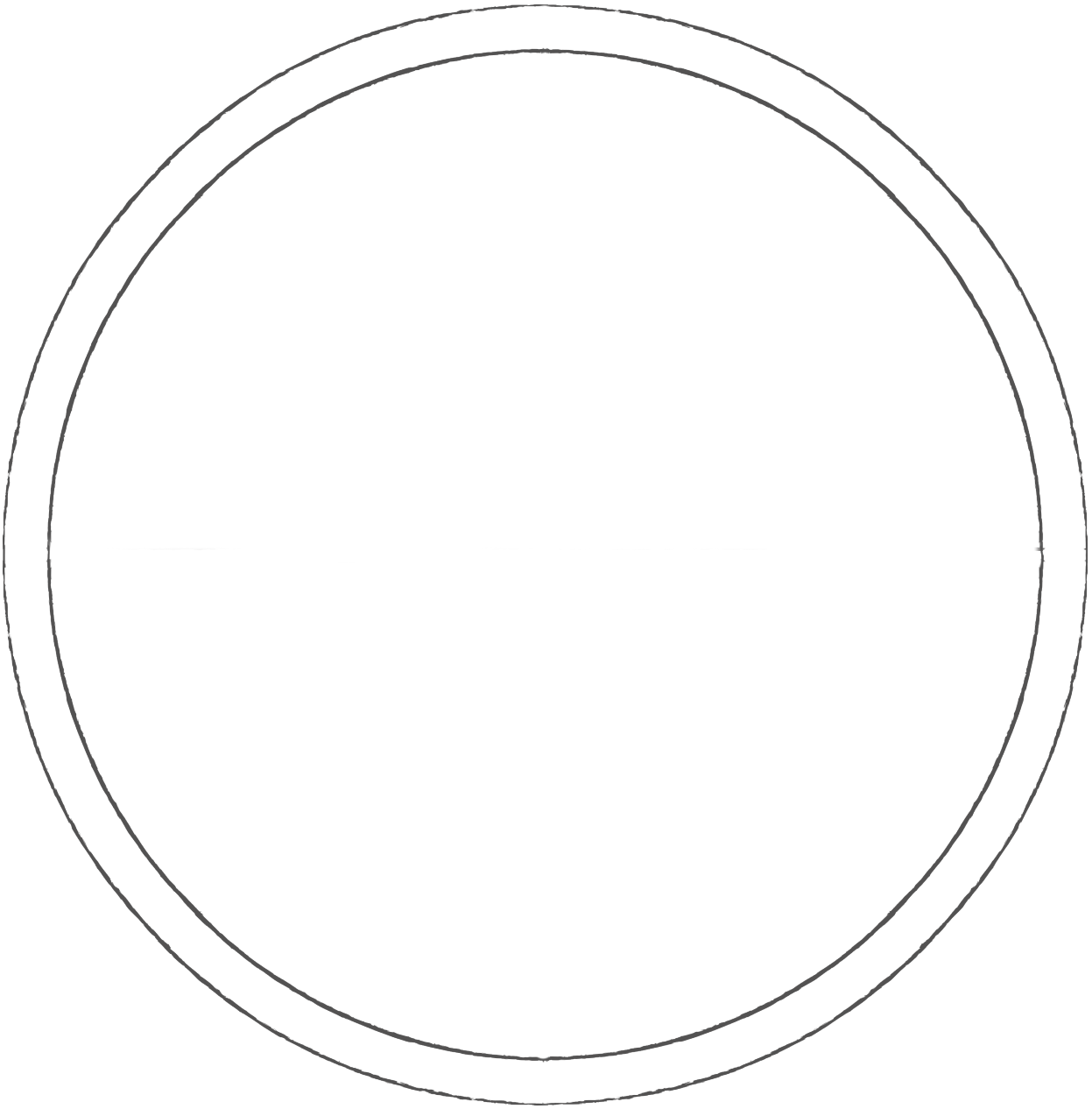

Then into **quarters**.
3. How many **quarters** are there in a **half**?
4. What's another way to write a **half**? _____
5. What's another way to write a **quarter**? _____

Can you help our pizzaiolo make pizzas?

Use the toppings on the next page to help out!

1. A pizza with 1/2 tomato and 1/2 basil
2. A pizza with 1/4 tomato, 1/4 basil and 1/2 peppers
3. A pizza with 3/4 mushroom and 1/4 basil

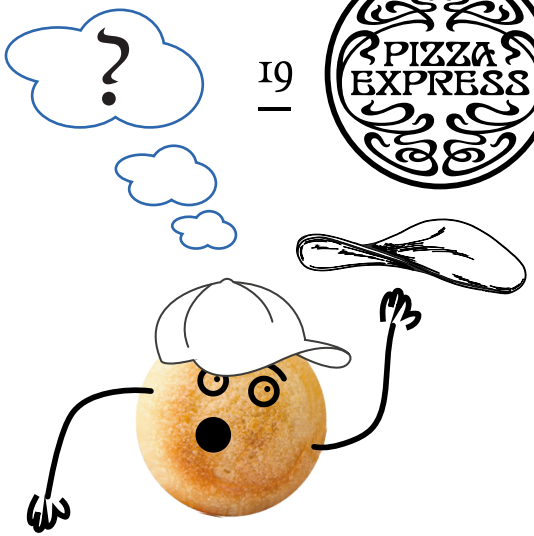

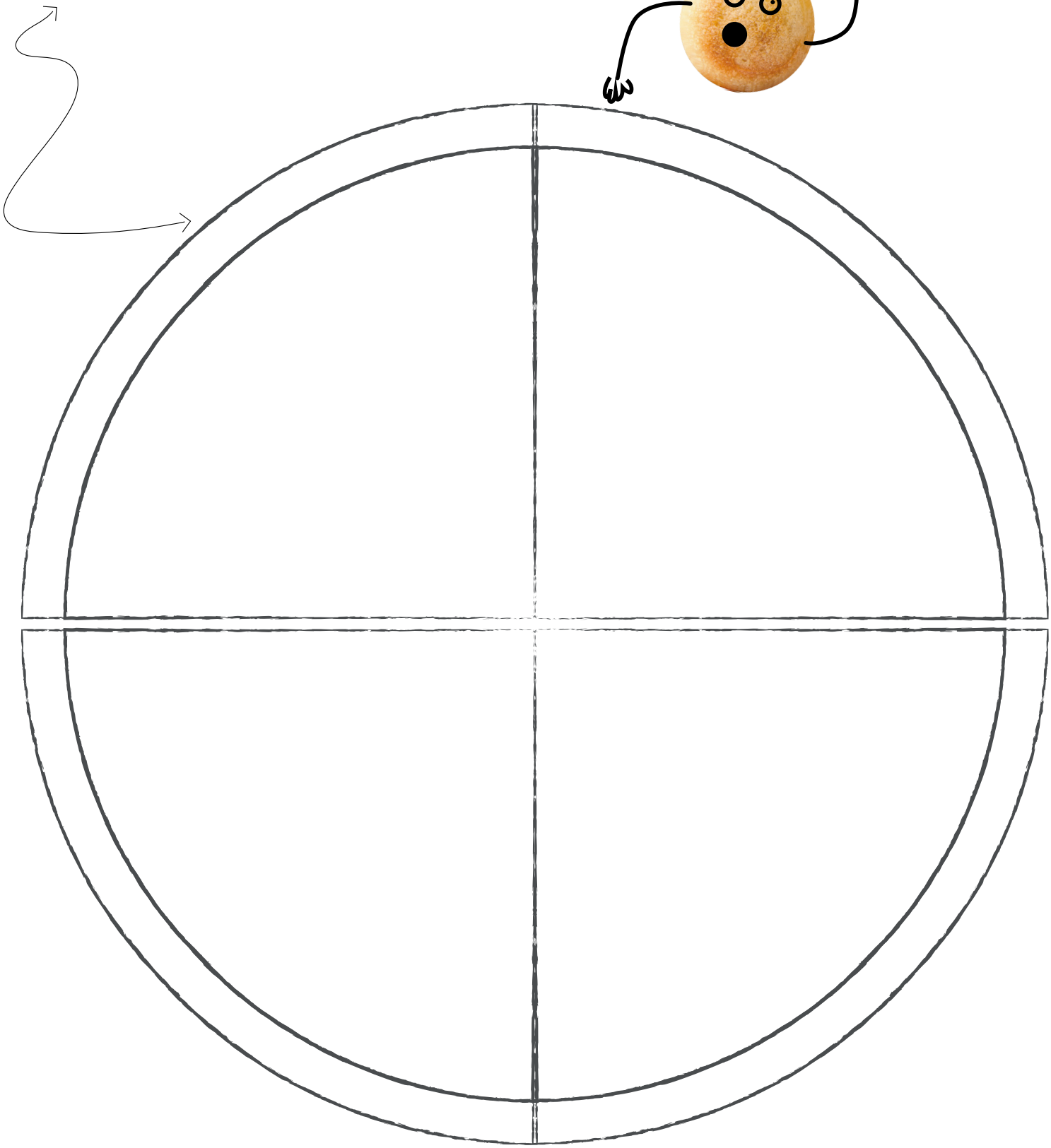

Get an adult to help you cut out these pizza toppings!

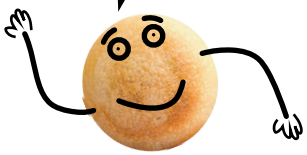

Piccolo Corner

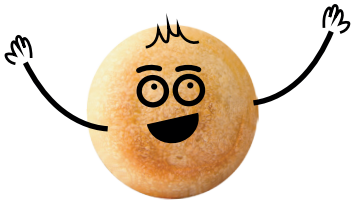

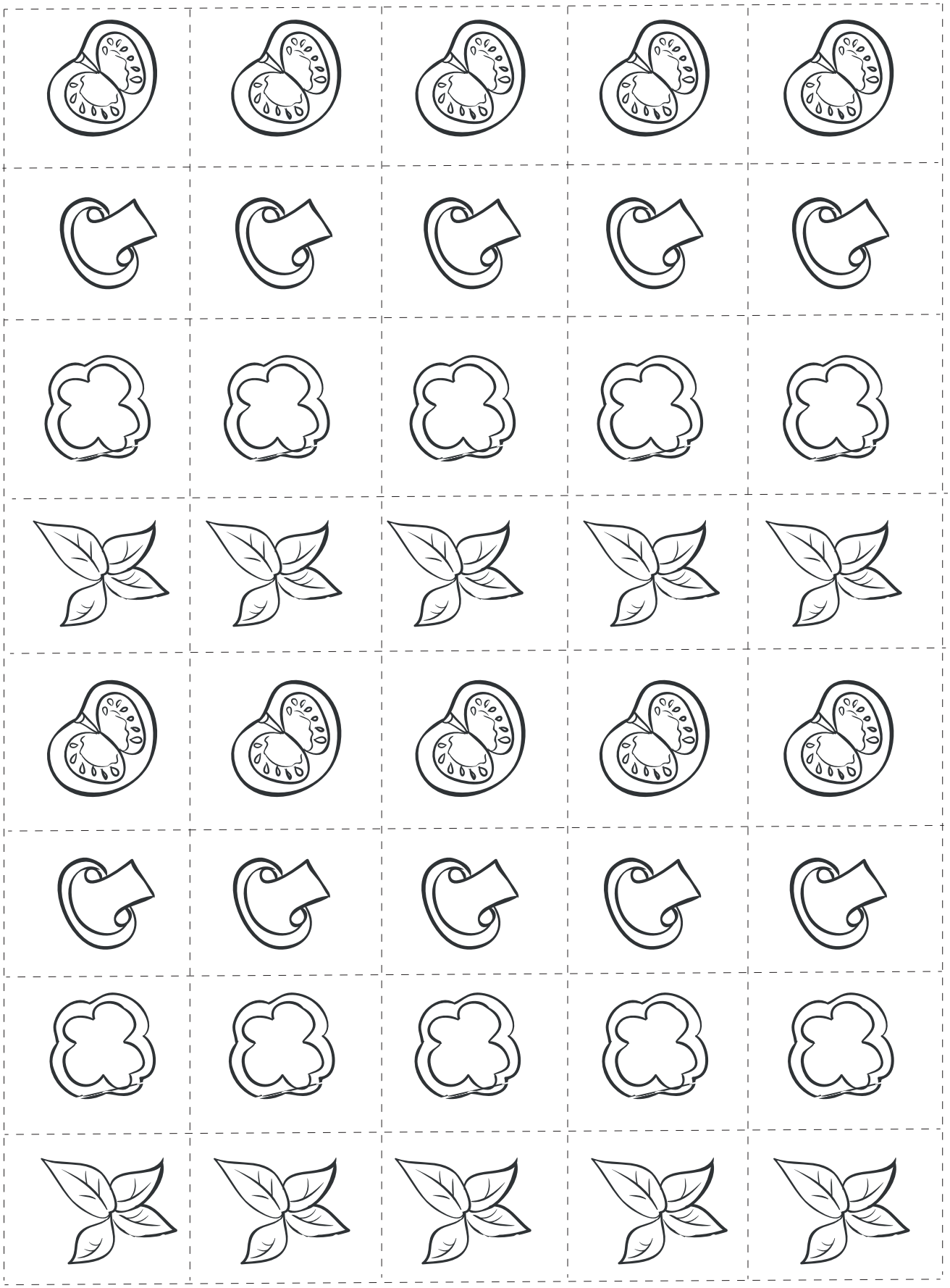